One Quarter

One quarter can be written $\frac{1}{4}$ or $\frac{2}{8}$ or $\frac{3}{12}$

One quarter of each of these figures is shaded:

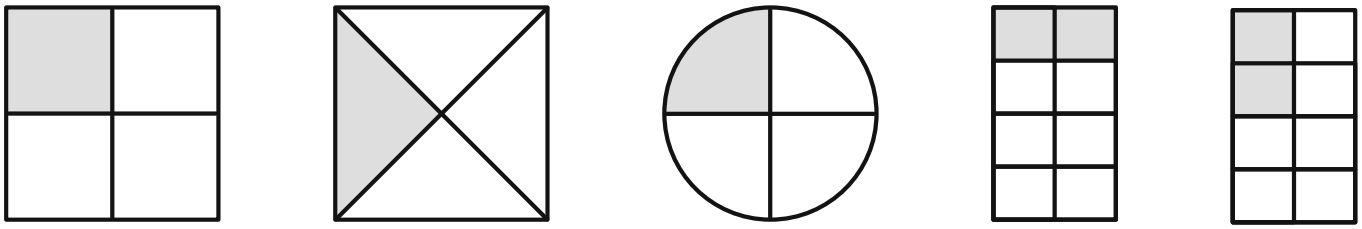

Colour one quarter of each of these shapes:

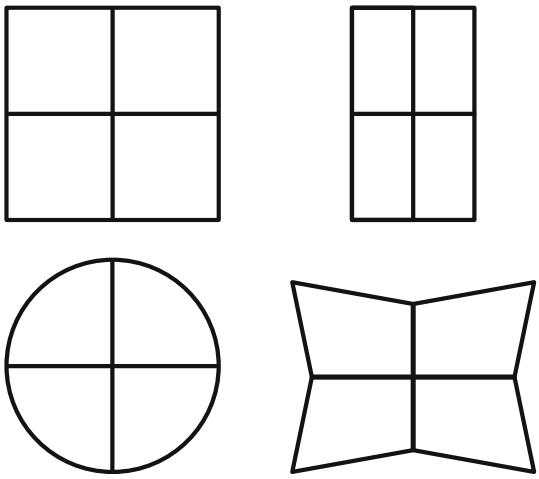

What number is a quarter of 4? _____

What number is a quarter of 8? _____

What number is a quarter of 12? _____

What number is a quarter of 16? _____

What number is a quarter of 20? _____

What number is a quarter of 40? _____

Colour one quarter of each of these groups of animals:

a.

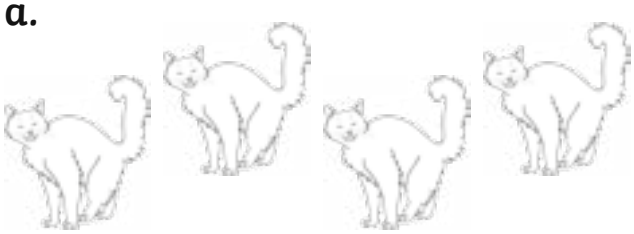

b.

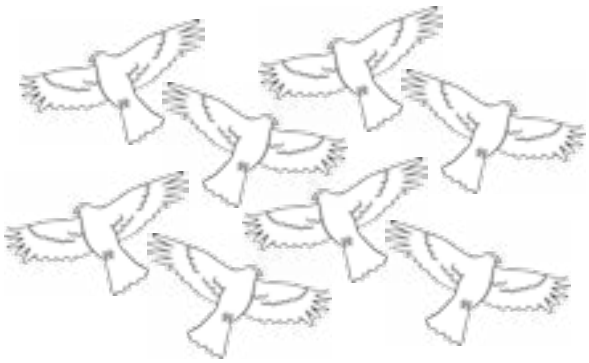

c.

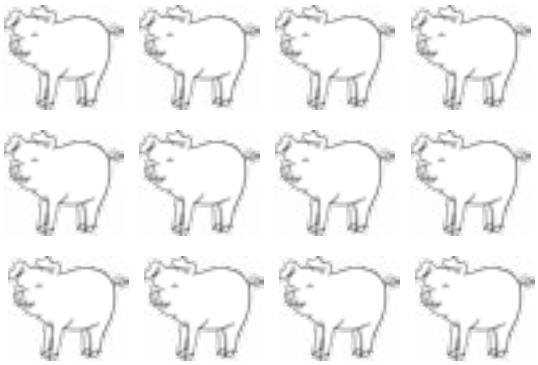

One Quarter **Answers**

One quarter can be written $\frac{1}{4}$ or $\frac{2}{8}$ or $\frac{3}{12}$

One quarter of each of these figures is shaded:

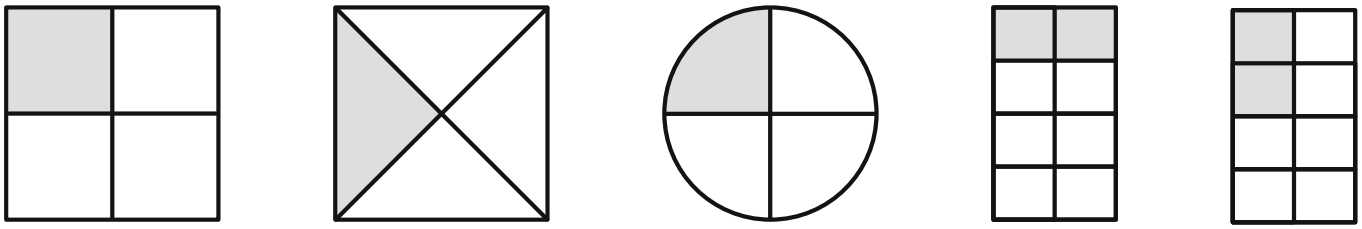

Colour one quarter of each of these shapes:

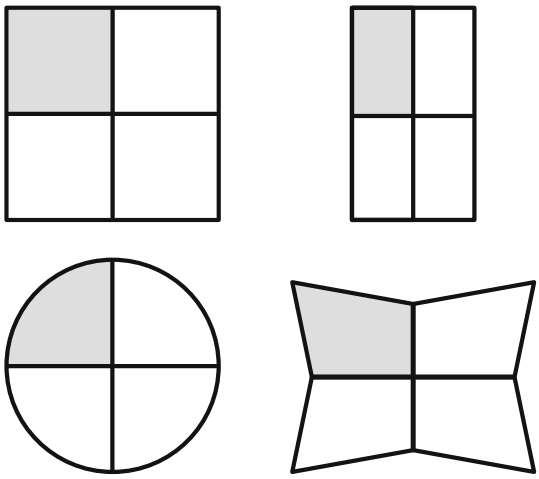

What number is a quarter of 4?	**1**
What number is a quarter of 8?	**2**
What number is a quarter of 12?	**3**
What number is a quarter of 16?	**4**
What number is a quarter of 20?	**5**
What number is a quarter of 40?	**10**

Colour one quarter of each of these groups of animals:

a.

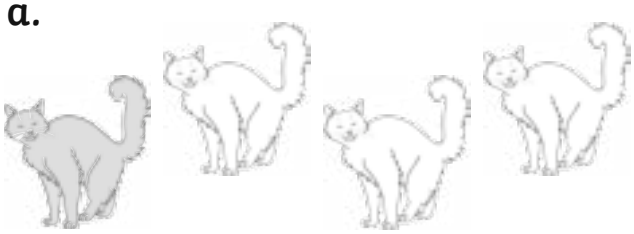

b.

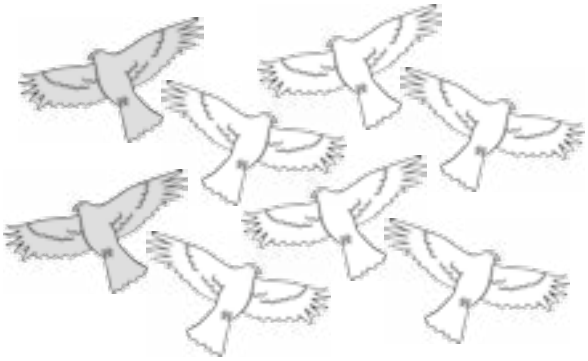

c.

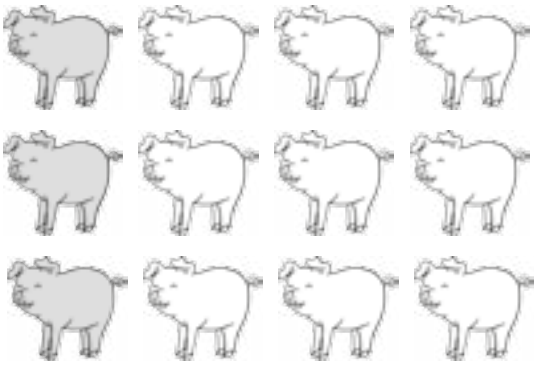